Name:_____

Time: Nearest Minute
(No Numbers on the Clock Face)

Telling Time

Write the time shown on each clock.

a.

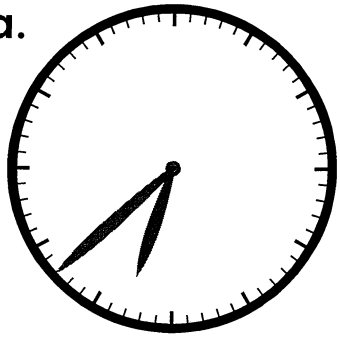

_____ : _____

b.

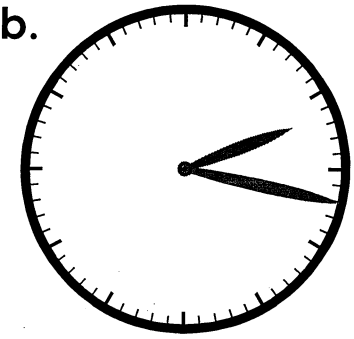

_____ : _____

c.

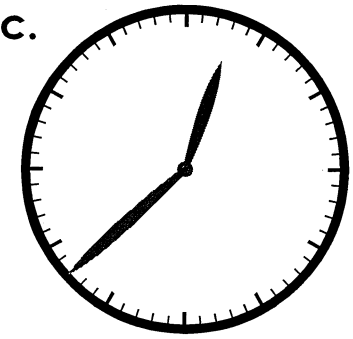

_____ : _____

d.

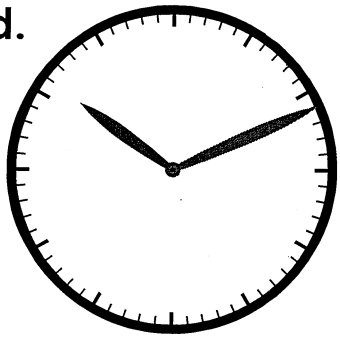

_____ : _____

e.

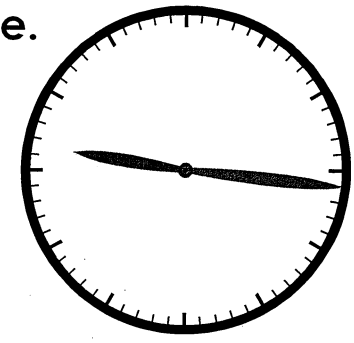

_____ : _____

f.

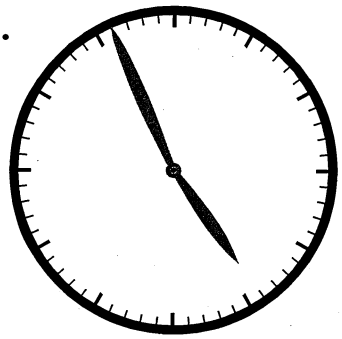

_____ : _____

g.

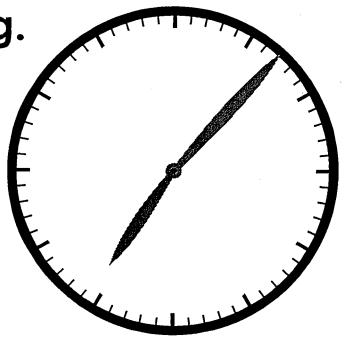

_____ : _____

h.

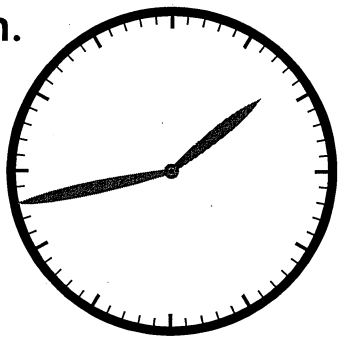

_____ : _____

i.

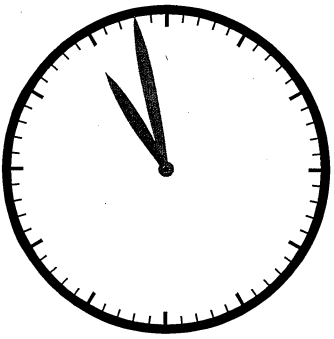

_____ : _____

ANSWER KEY

Time: Nearest Minute
(No Numbers on the Clock Face)

Telling Time

Write the time shown on each clock.

a.

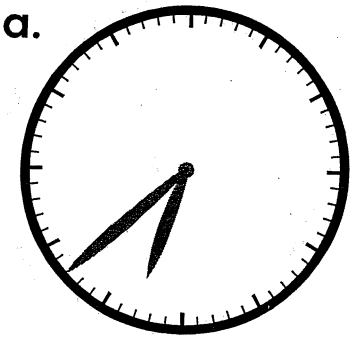

6:38

b.

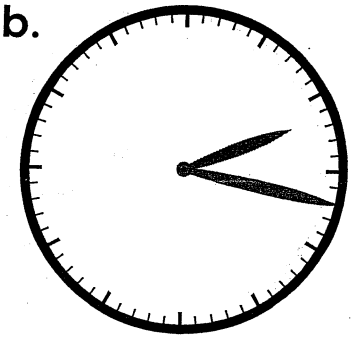

2:17

c.

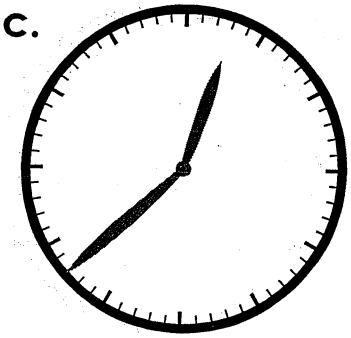

12:38

d.

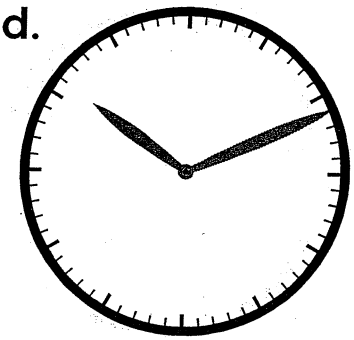

10:11

e.

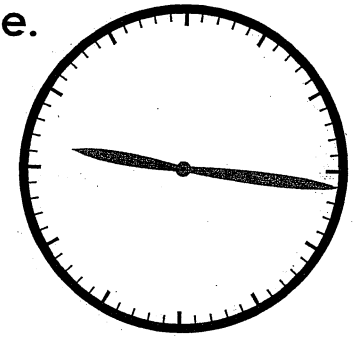

9:16

f.

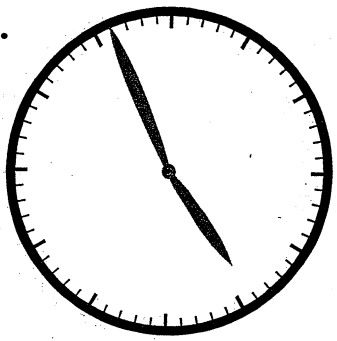

4:56

g.

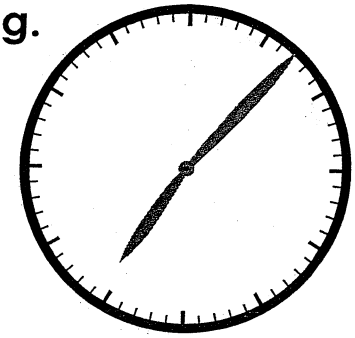

7:07

h.

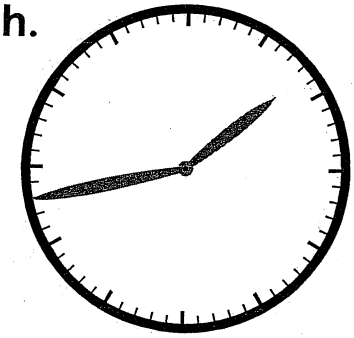

1:43

i.

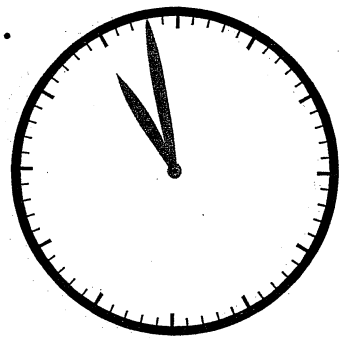

10:58